In allebei de vakken moeten evenveel peren komen te staan.
Teken er aan de rechterkant het juiste aantal erbij.

1.

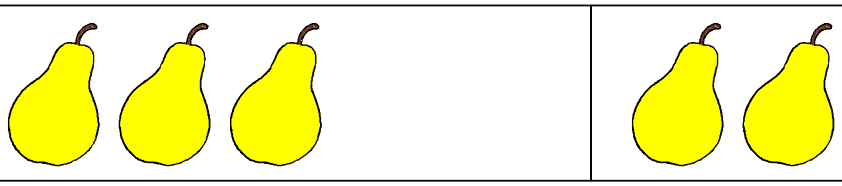

2.

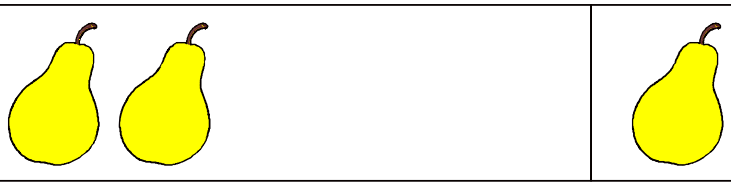

3.

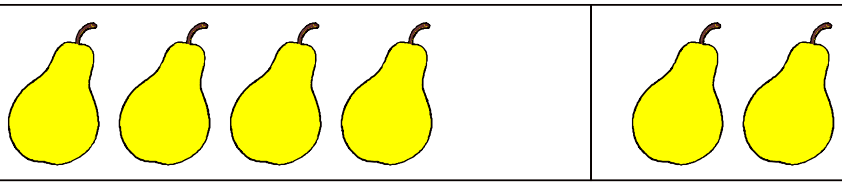

4.

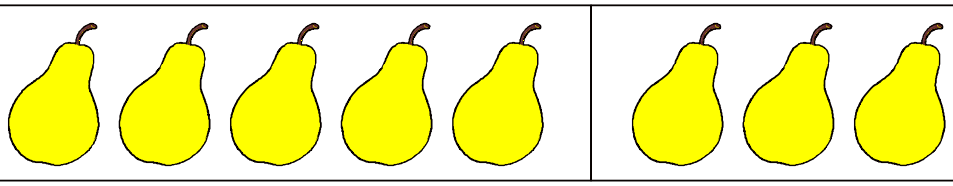

5.

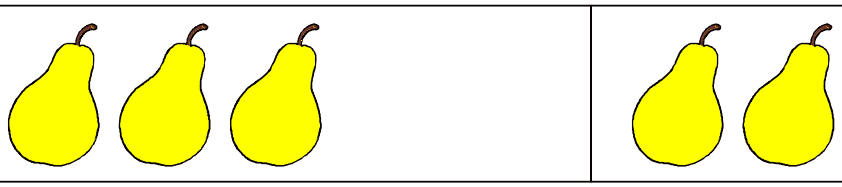

6.

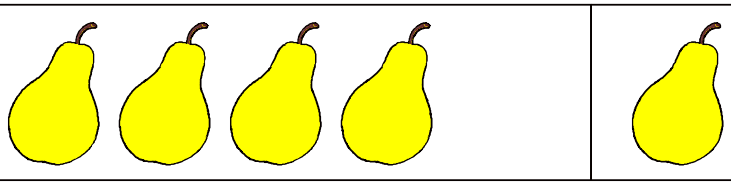

7.

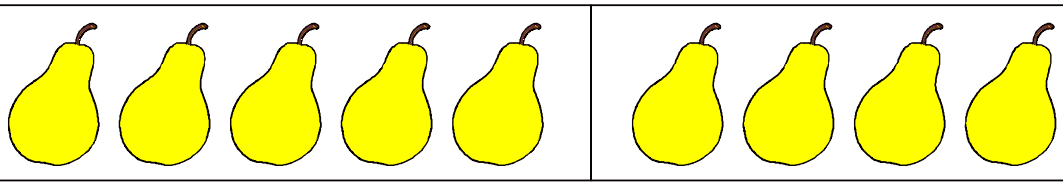

8.

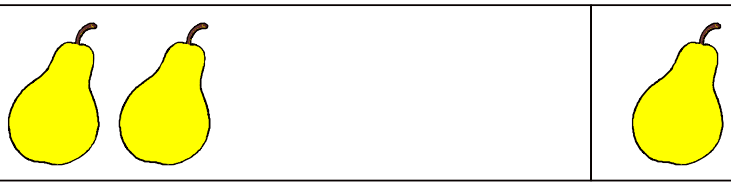

© 2009 basisschoolmateriaal.nl & licentiepartners